Area of a Rectangle

Find the areas of the following rectangles:

a)

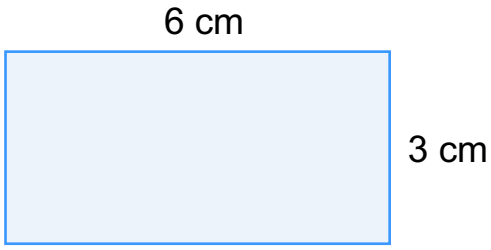

Area = ☐

b)

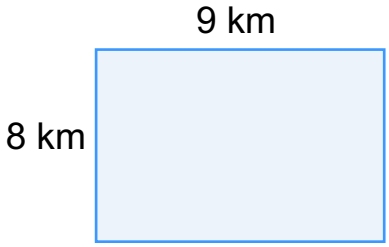

Area = ☐

c)

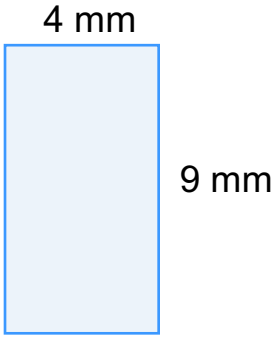

Area = ☐

d)

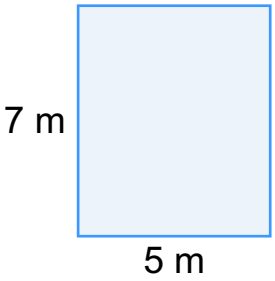

Area = ☐

e)

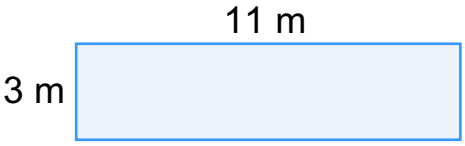

Area = ☐

f)

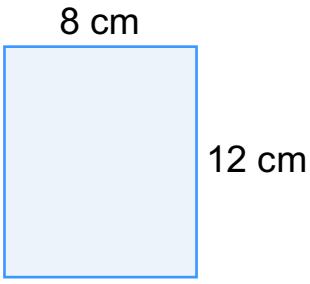

Area = ☐