Comparing Temperatures

Answers

a)

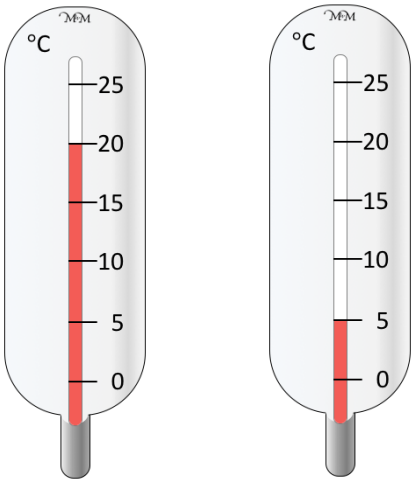

20 – 5 = 15

15°C

b)

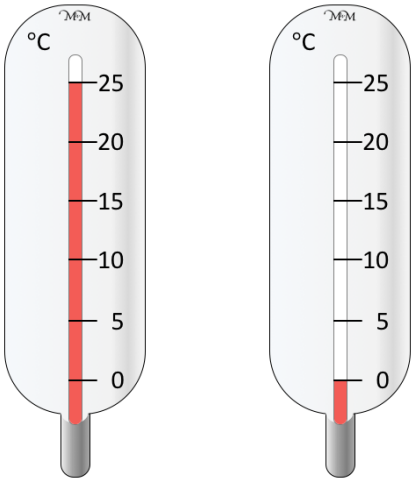

25 – 0 = 25

25°C

c)

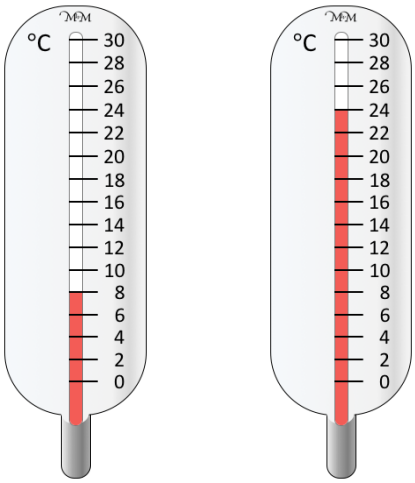

24 – 8 = 16

16°C

d)

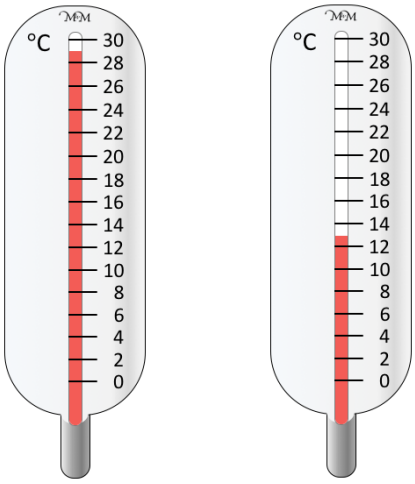

29 – 13 = 16

16°C

e)

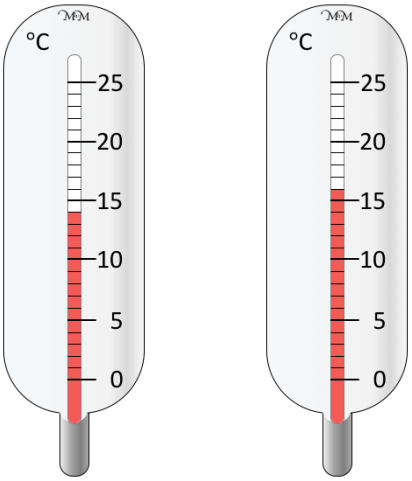

16 – 14 = 2

2°C

f)

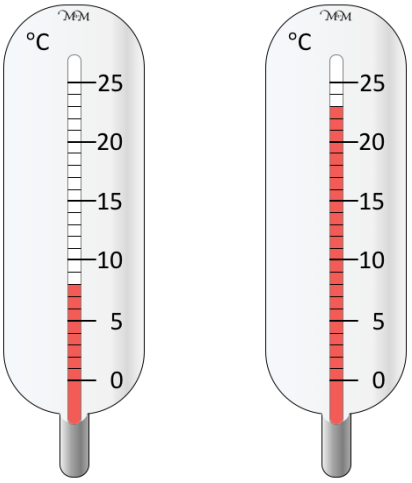

23 – 8 = 15

15°C