Name:

Compare the Coins by Using Symbols

Write the appropriate sign (<, >, =) in the box.

1. 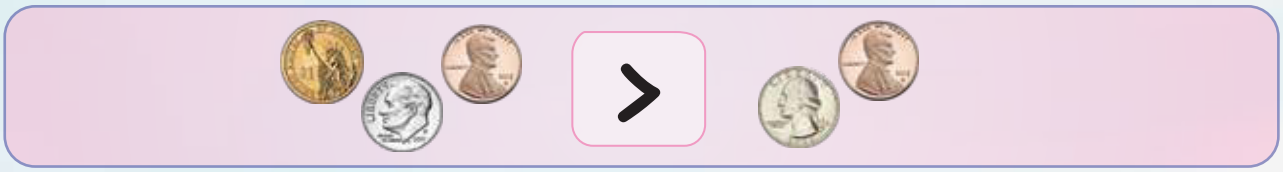

2. 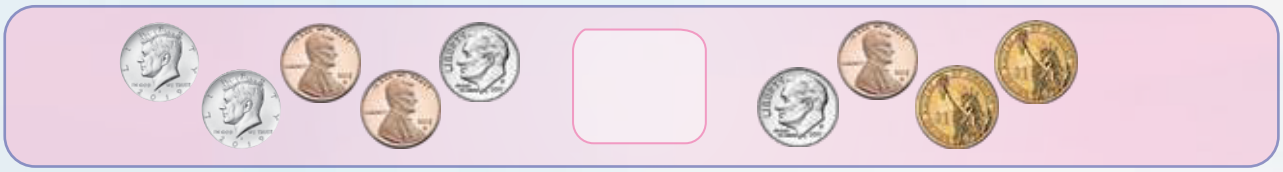

3. 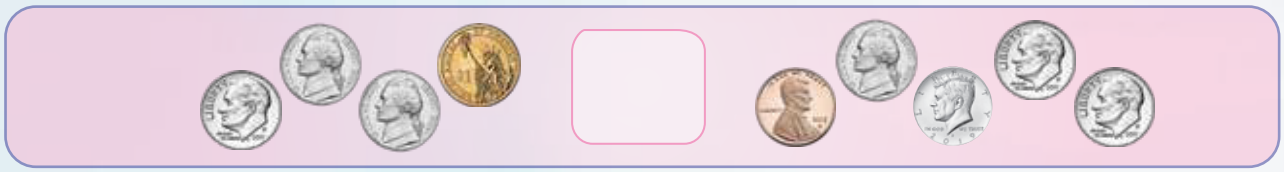

4. 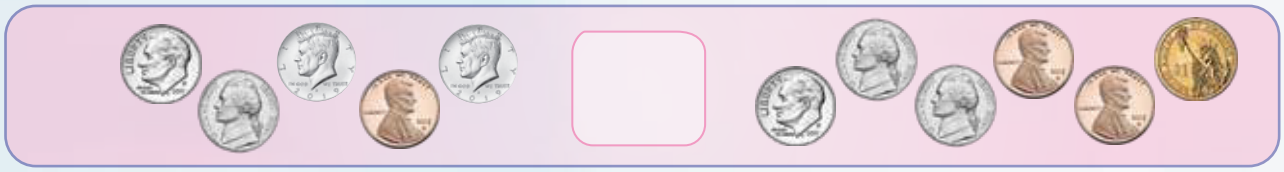

5. 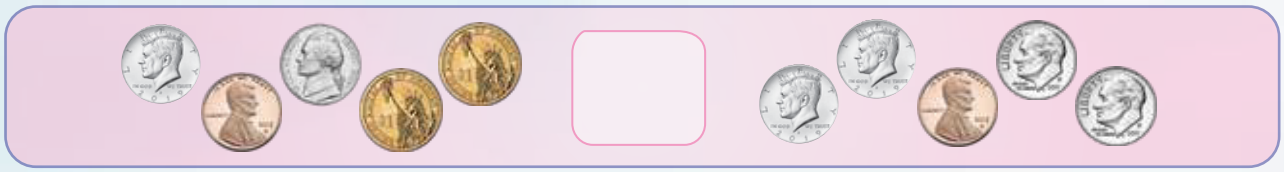

6. 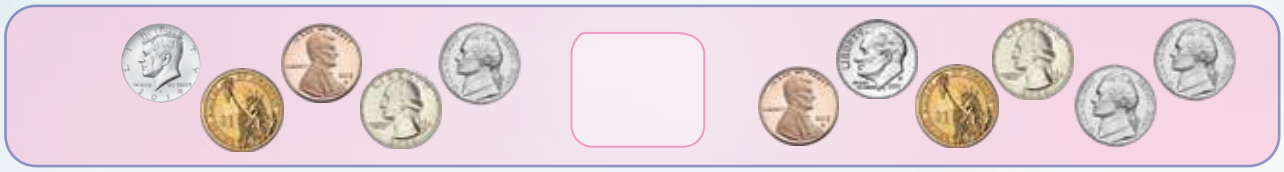

7. 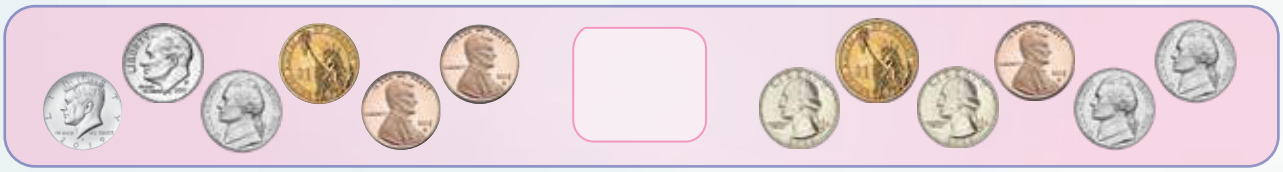

8. 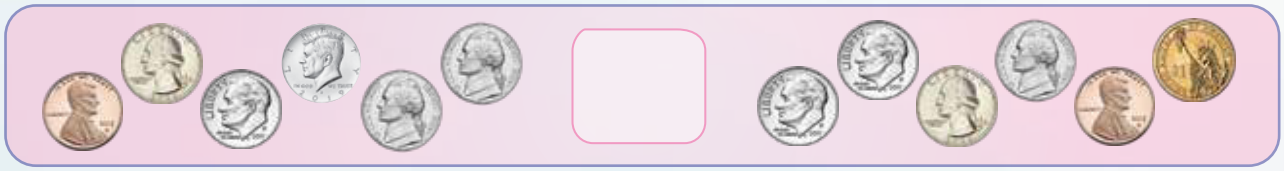

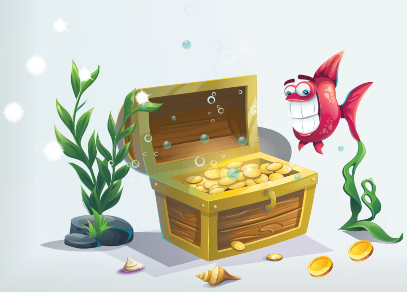

You've Got This Math

Math and More for Teachers and Parents

Name:

Write the appropriate sign (<, >, =) in the box.

1. 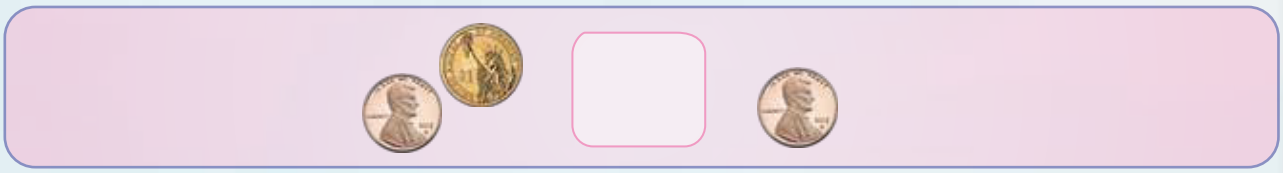

2. 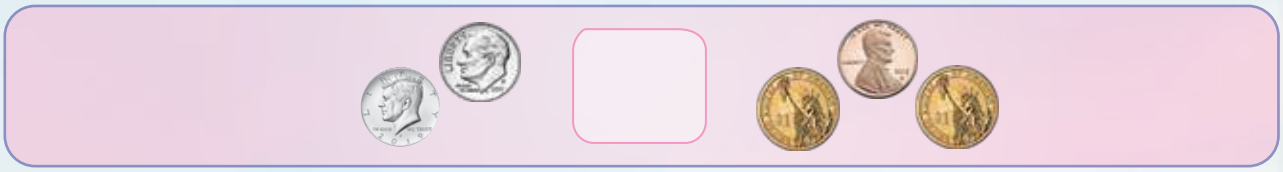

3. 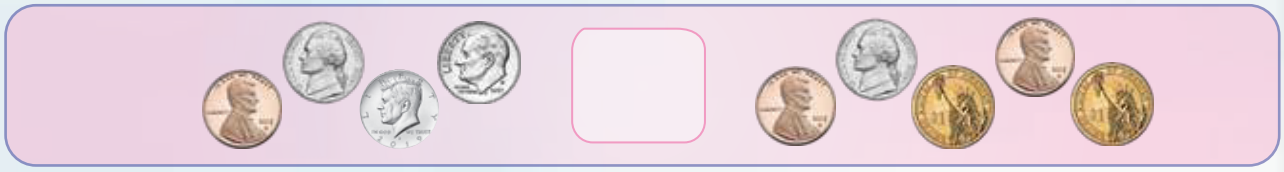

4. 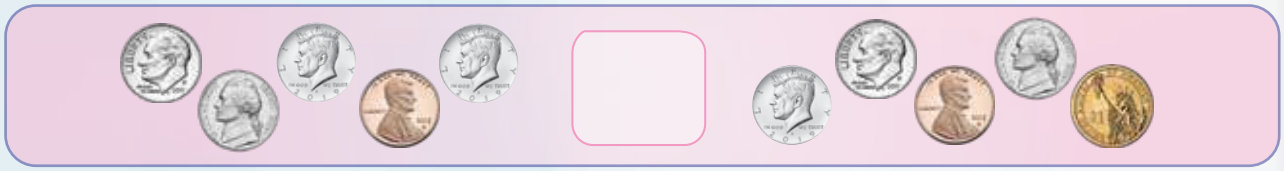

5. 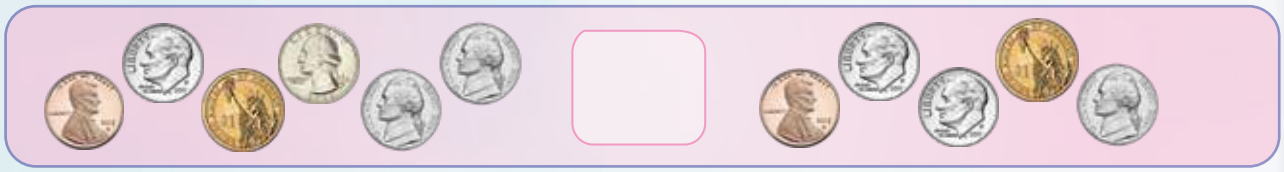

6. 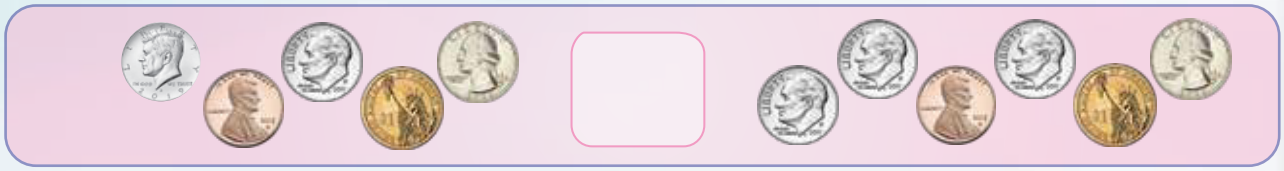

7. 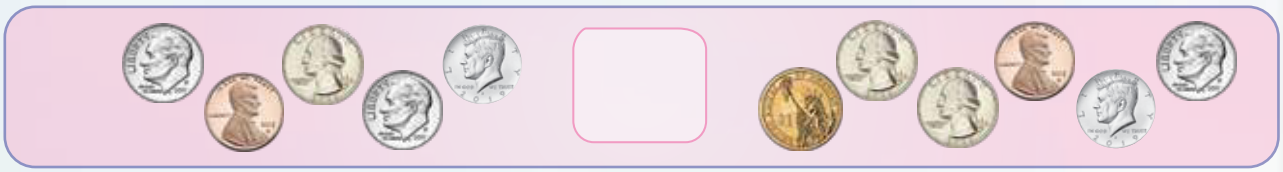

8. 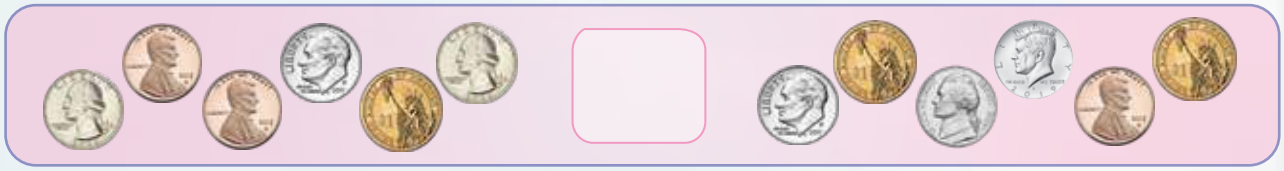

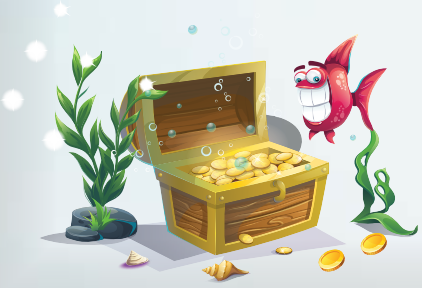

You've Got This Math

Math and More for Teachers and Parents